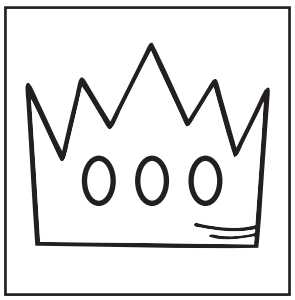

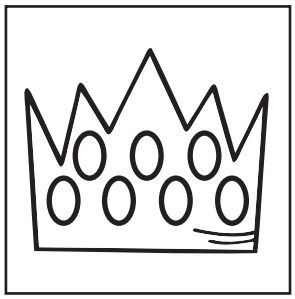

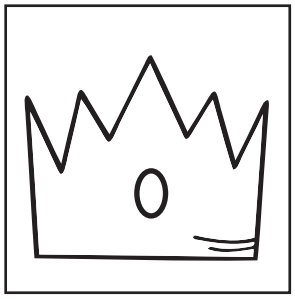

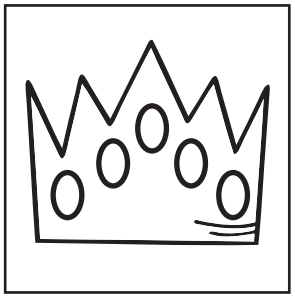

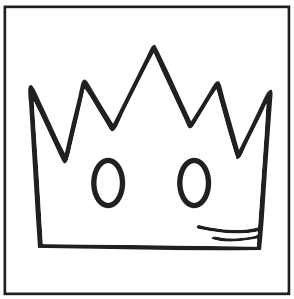

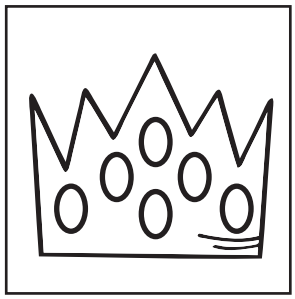

Hoeveel diamanten op de kroon?
Trek een lijn naar het goede cijfer.

1

3

5

7

6

2